Name: _____ Date: _____

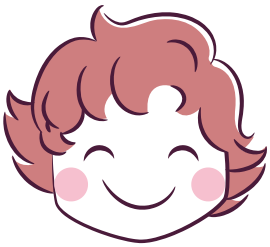

ADDITION

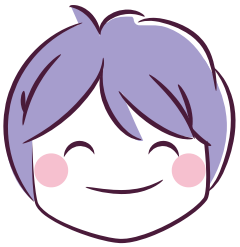

Solve and write the sum.

▲ + 2

12	14
15	
11	
16	
18	

▲ + 3

17	
12	
16	
15	
14	

▲ + 4

14	
16	
12	
11	
13	

▲ + 5

13	
11	
14	
15	
12	

NurseriesAndSchools.org
Explore ★ Empower ★ Decide